VISUAL PHYSICS ONLINE

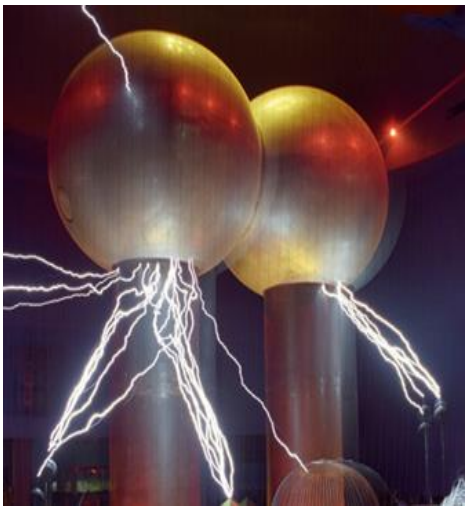

MODULE 4.1

ELECTRICITY

ELECTRIC FIELD

Electric field $\vec{E}$

Vector

Direction same as the force that would be exerted on a positive charge

Magnitude $\left|\vec{E}\right| \equiv E$

Components [2D]

$$\vec{E} = E_x \hat{i} + E_y \hat{j}$$

S.I. units

$N.C^{-1}$ (newton / coulomb)

$V.m^{-1}$ (volt / metre)

$$\vec{F} = q\vec{E}$$

Before proceeding with the notes on electric fields, review the topic on scalar and vector fields and watch the video on electric fields

Review scalar and vector fields

Watch video

As you watch the video, make a summary of the key point.

A **scalar field** is a region of space where some physical quantity has a definite value at every point.

A **vector field** is a region of space where the vector quantity is specified by its magnitude and direction at every point.

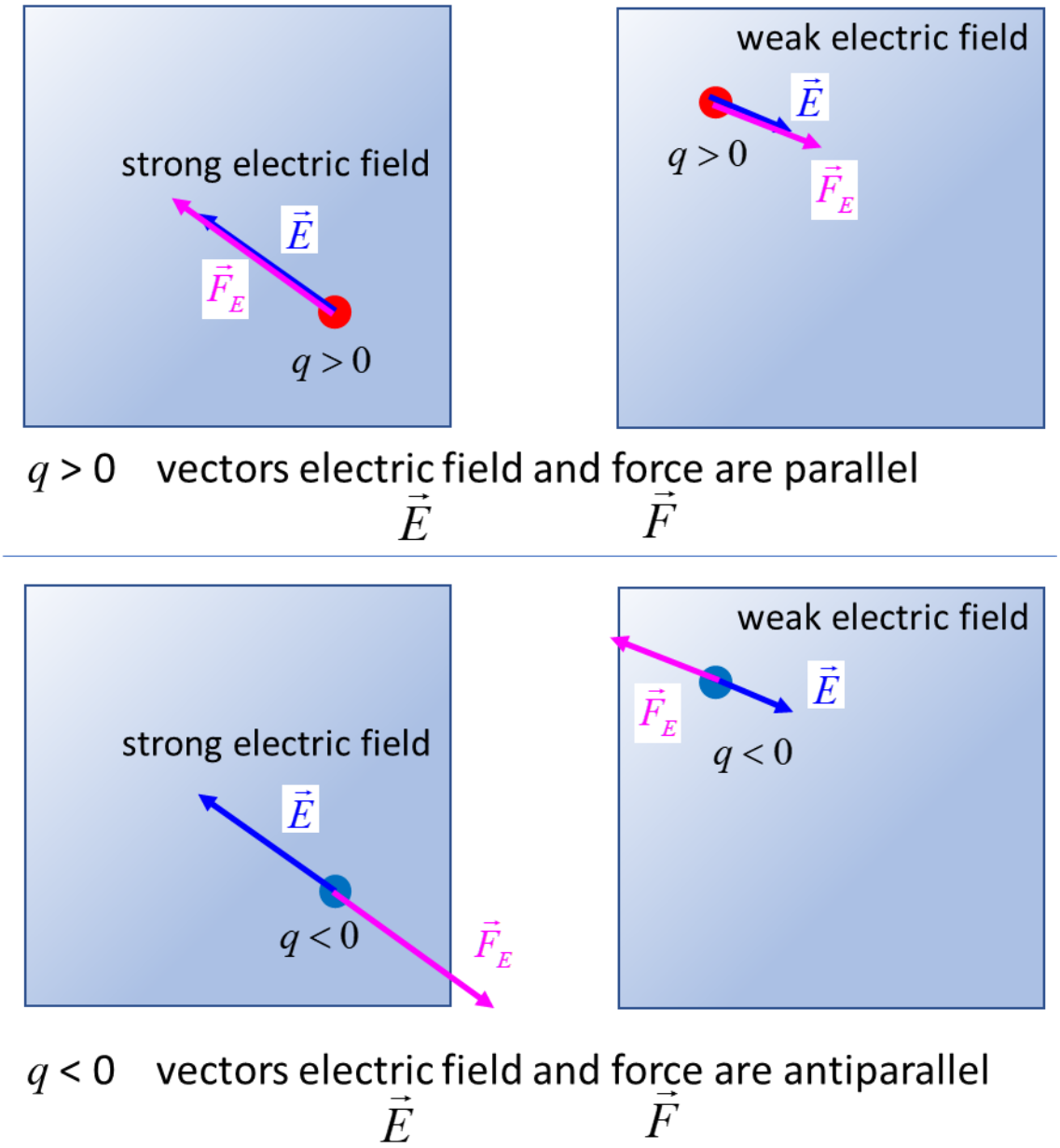

An electric field $\vec{E}$ is a region where an object of charge q will experience an electric force F_E.

(1) $\vec{F}_E = q\vec{E}$

At each point in the electric field space, the magnitude of the force is $\left|\vec{F}_E\right| = |q|\left|\vec{E}\right|$ and the direction of the electric force is in the same direction as the force that would be exerted on a positive charge

placed at that point. Equation (1) is only **valid** if the charge q does not change the electric field.

$$\vec{F} = q\,\vec{E}$$

Fig. 1. The direction of the electric field is in the direction of the force that would act upon a positive charge. $\vec{F}_E$ is the electric force acting on the charge q at the location where the electric field is $\vec{E}$.

How are electric fields produced?

We know that electric charges exert attractive or repulsive forces on other charges. So, any **charge distribution** gives rise to an electric field. Another way in which electric fields are generated is due to the fact that a **changing magnetic field induces a changing electric field**. The reverse is also true, a **changing electric field induces a changing magnetic field**. This is how electromagnetic waves propagate through space: a changing magnetic field induces a changing electric field which generates a changing magnetic field, and so on and on. An electromagnetic wave is self-propagating.

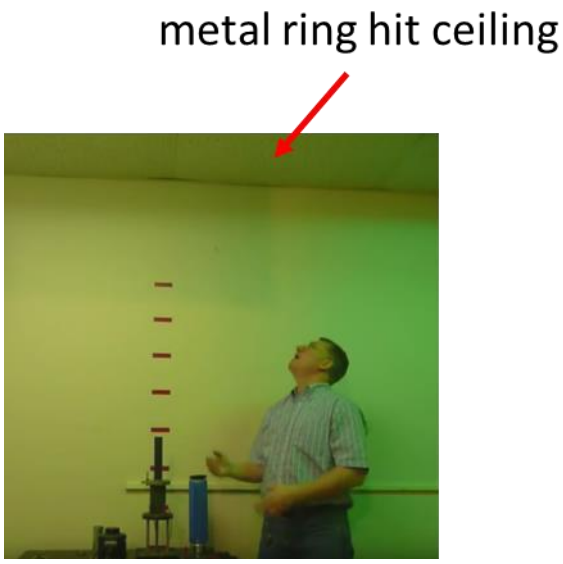

Watch video jumping ring

Fig. 2. An alternating magnetic field from the coil induces a changing electric field in the metal ring. The induced electric field in the ring generates a current in the ring. The current in the ring creates a magnetic field which opposes the original magnetic field from the coil – the metal ring is repelled from the coil and is projected so high that it hits the ceiling.

The magnitude of the electric field $\left|\vec{E}\right| \equiv E$ around a **single point-like charge** Q is given by

(2) $$\left|\vec{E}\right| \equiv E = \frac{1}{4\pi\varepsilon}\frac{Q}{r^2}$$ **inverse square law**

When an object of charge q is placed within this field $\vec{E}$, it will experience an electric force F described by Coulomb's Law

(3) $$\left|\vec{F}\right| \equiv F = \frac{1}{4\pi\varepsilon}\frac{|q|\,|Q|}{r^2}$$ **Coulomb's Law**

$$F = |q|\,E$$

The concept of electric field is much more powerful than the concept associated with electrical force. The physical quantity electric field is used extensively in describing electromagnetic phenomena, whereas force is barely used. The concept of electric field is useful in visualizing electrical interactions taking place via an electric field. Consider two charge objects A and B that are initially a fixed distance apart. Suddenly the charged object B is moved away from A so the separation distance increases. The charged object A does not feel a different force or different electric field instantaneously. Rather, at the location of the charged object A, the force on A and the electric field at this point does not change in the time required for light to travel from B to A. So, disturbances in the electric field arising from accelerated charges are propagated at the finite speed of light.

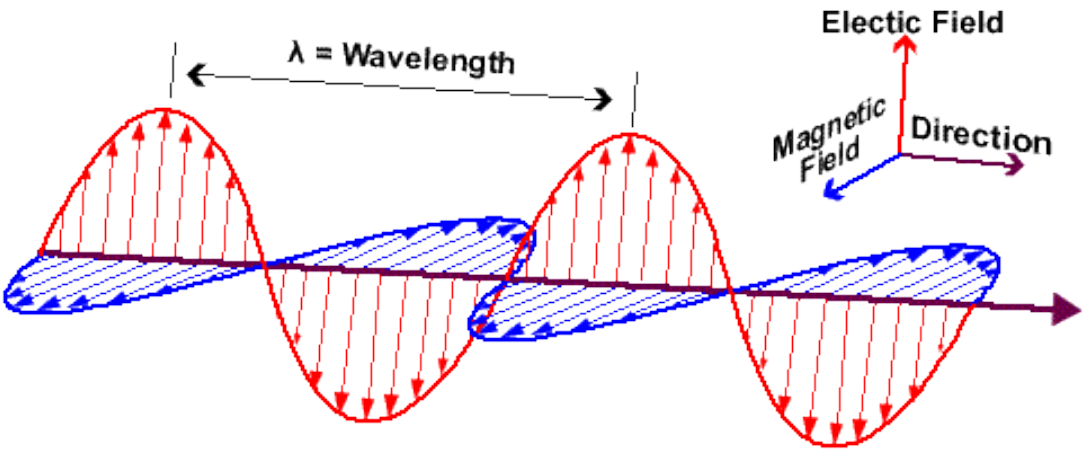

Fig. 3. Self-propagating electromagnetic wave.

This is no mere accident. Light consists of electric and magnetic fields travelling through space. An electric field become detached from the electric charge generating it. Such electric and magnetic fields (electromagnetic waves) are physically real in the sense that one can attribute to them such “mechanical” properties as energy and momentum.

Electric field lines (electric lines of force)

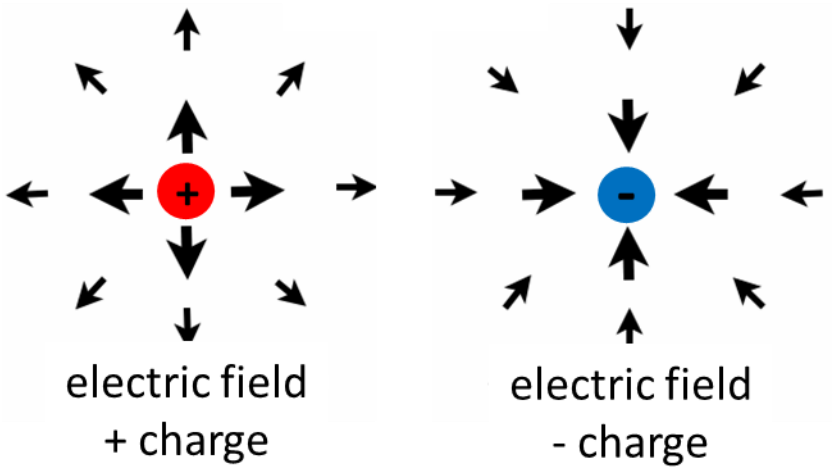

Fig. 4. The electric field of a point-charge represented by $\vec{E}$ vectors.

One may use a number of vectors to represent an electric field. The vectors all point radially outward for a positive point-like charge (radially inward for a negative charge) and their magnitude (length) is chosen to be inversely proportional to the square of the distance from the charge.

However, this is not the best way to visually represent an electric field since the length of the arrows are generally too small to view when the electric field has a small value. We can map an electric field by using electric field lines. The direction of the lines gives the electric field direction and the number of field lines per unit area (density of electric field lines) gives the magnitude of the electric field. The tangent to an electric field line at any point gives the direction of the electric force on a positive charge. The electric field lines are a very useful means of visualizing the electric field. The electric field is a real

physical quantity that can be measured, however, the lines which represent the field are a useful fiction.

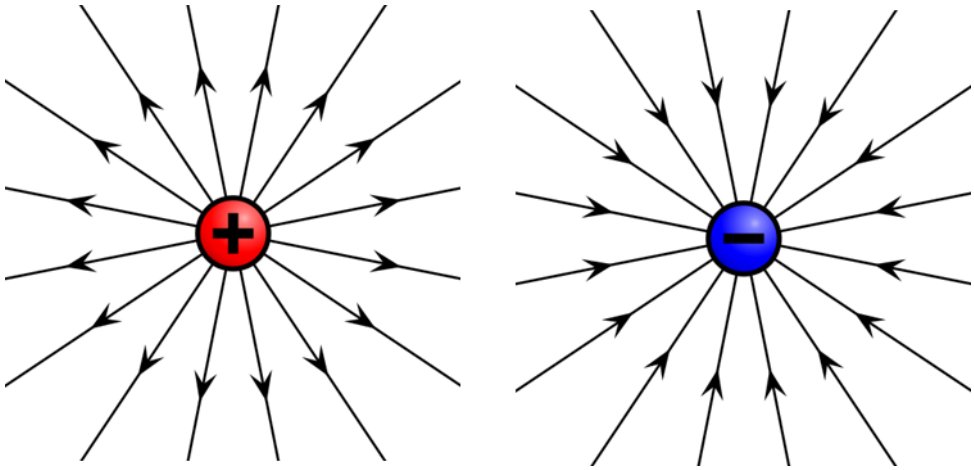

Fig. 5. Electric field surrounding point-like charged objects represented by electric field lines in one plane through the centre of the charged objects.

Electric field lines originate from positive charges and terminate on negative charges.

When the field lines are crowded together the field is strong.

Where the lines are uniformly (equally) spaced and parallel, the field is uniform (constant).

Any object carrying a single charge (either positive or negative), when viewed from a great distance will have an electric field of a point-like charge where $E \propto 1/r^2$.

The field lines do not show the trajectories of a charged particle released in an electric field. However, knowing the electric field, one finds the force acting on the object from which one can compute the particle's acceleration, then velocity, then displacement at all times given the initial velocity of the charged particle.

[2D] view only.

For the point-like charged object, the number N of electric field lines passing through any spherical shell is constant. The density of the electric field lines at a distance r from the centre of the charged object is given by the number of field lines divided by the surface area of shell

$$density = \frac{N}{4\pi r^2} \quad \Rightarrow \quad E \propto \frac{1}{r^2}$$

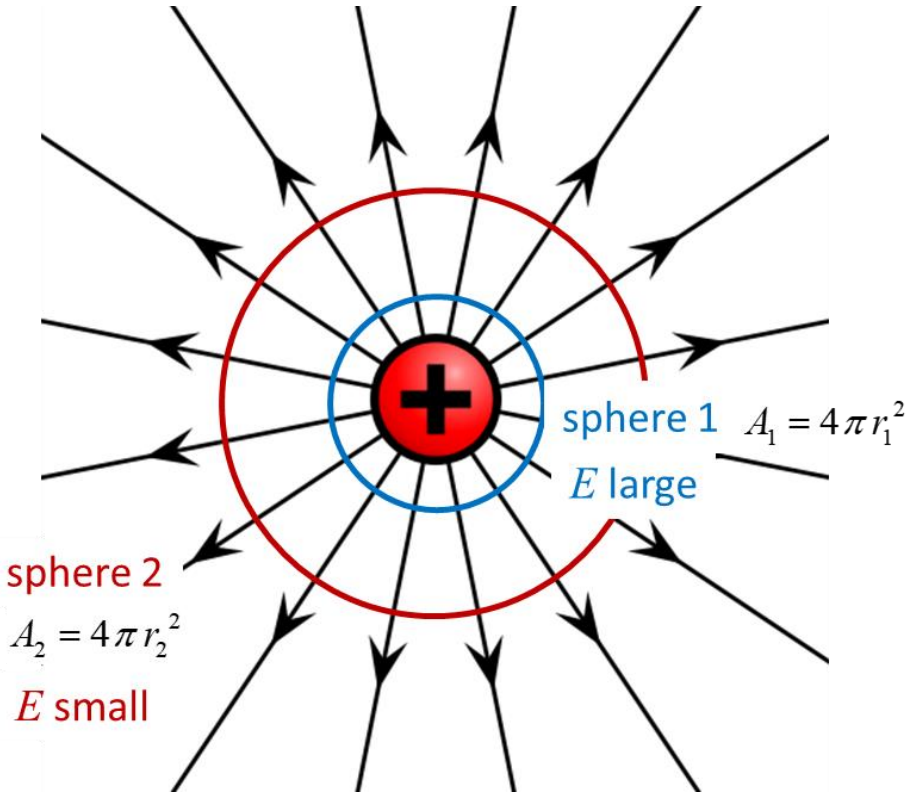

Figure 6 shows the [2D] electric field line representation surrounding a positive charge. Note: In [3D] the electric field lines point outwards in all direction. The density of the electric field lines increases as the distance from the charge decreases.

Fig. 6. The electric field is inversely proportional to the distance from the charged object as shown by the decrease in the density of the lines as the distance from the charged object increases. The electric field lines originate at the positive charge and terminate at infinity $r \to 0 \quad \Rightarrow \quad E \to 0$.

The number of field lines drawn from a charged object is proportional to the magnitude of the charge.

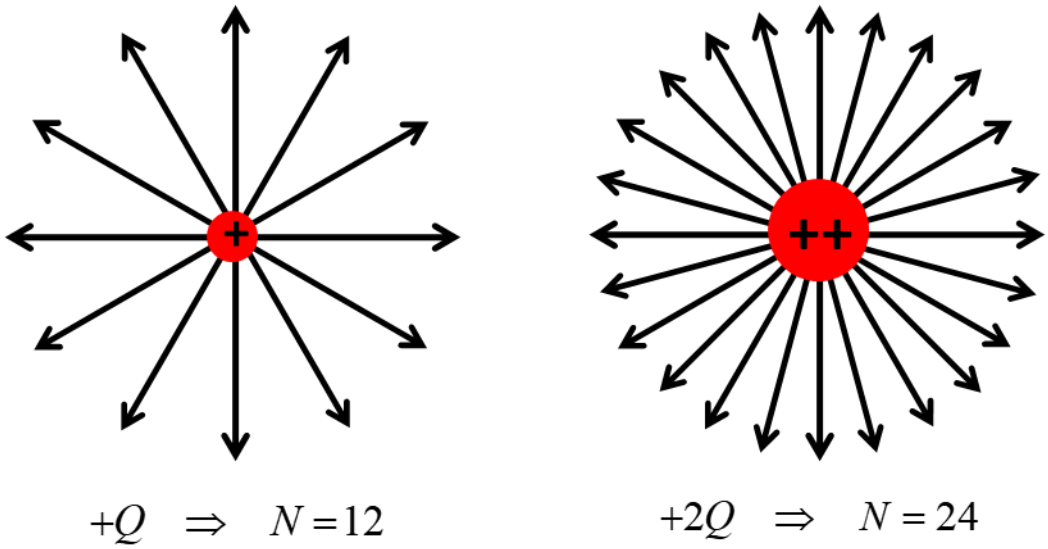

Fig. 7. The number of electric field lines drawn from a charged object is proportional to the magnitude of the charge.

In figure 7, for a charge $+Q$, 12 electric field lines are drawn and for the charge $+2Q$, 24 electric field lines are drawn.

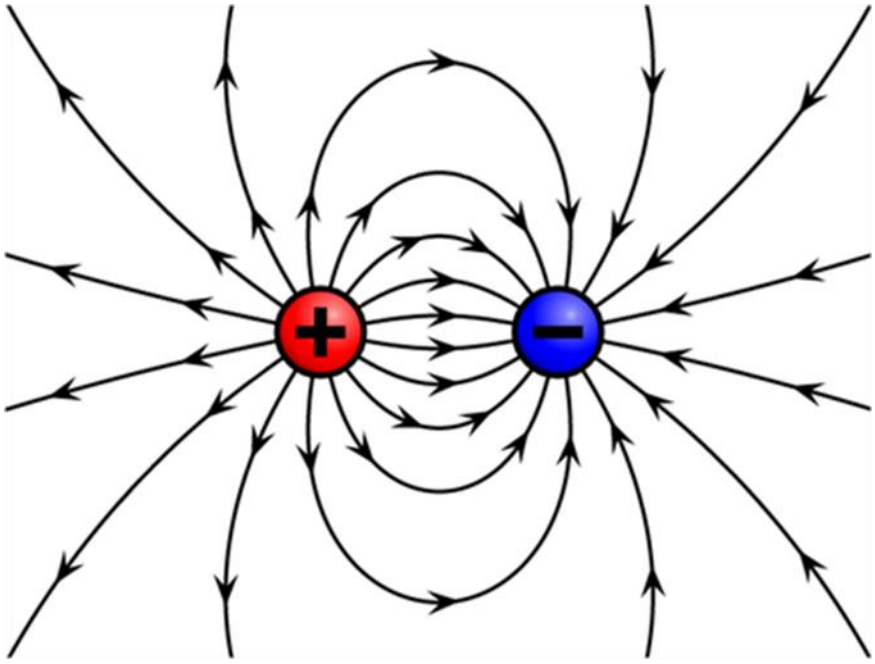

Fig.8. Electric field surrounding an electric dipole. The electric field lines originate from the positive charge and terminate at the negative charge.

Exercise 1

The electric field of an **electric dipole** is shown in figure 8. An electric dipole is composed of the two charges of equal magnitude but opposite sign separated by a fixed distance. The electric field lines originate from the positive charge and terminate on the negative charge.

Explain why the electric field between two equal and opposite charges is shown by the pattern in figure 8.

Print a copy of figure 8 or place a piece of paper on the screen and trace the pattern for a few lines.

Select three points on the field lines. Measure the distance from each of these points to the centres of the two charges.

Draw to scale from your distance measurements, the vectors for the force on a small positive test charge placed at each point. At each point add the two force vectors.

You should find that the resultant vectors are tangential to the electric field at these points.

Figure 9 shows the electric field pattern for the configuration of two equal positive charged objects separated by a fixed distance.

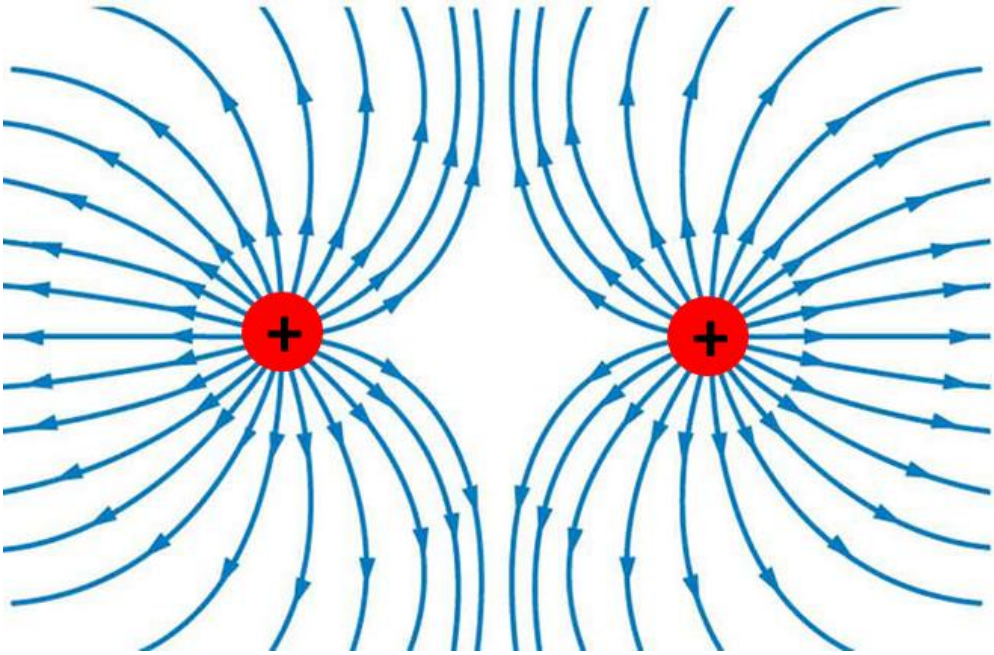

Fig. 9. Electric field pattern for two equal positively charged objects. Note: 24 electric field lines originate from each charge.

Example 1

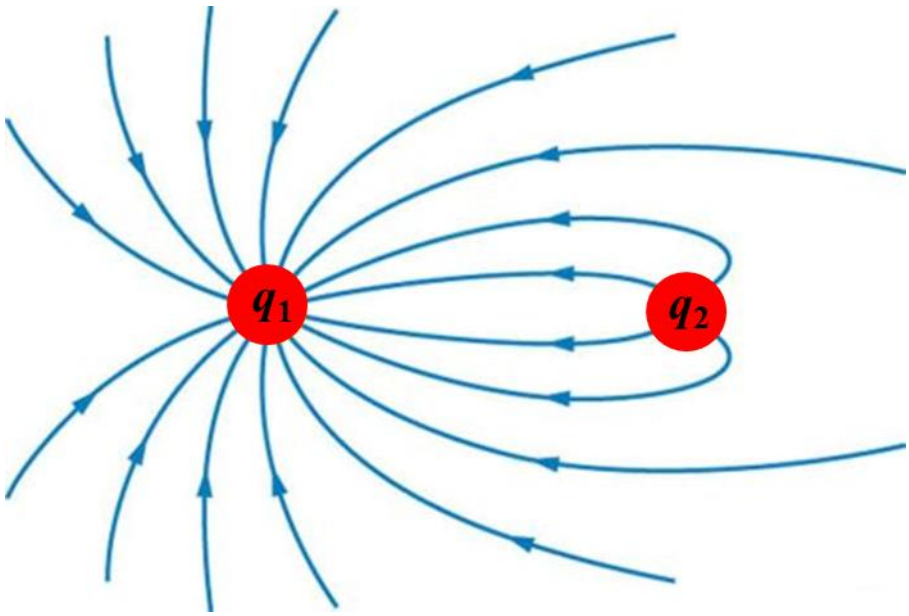

What are the sign of two two charged objects?

What is the ratio of the two charges q_1 / q_2?

Solution

The elctric field lines terminate on object 1, so, object 1 is negatively charged.

The elctric field lines orginate on object 2, so, object 2 is positively charged.

4 field lines originate from object 2 $N_2 = 4$

16 field lines terminate on object 1 $N_1 = 16$

The charge ratio is $q_1 / q_2 = 16 / 4 = 4 \quad q_1 = 4 q_2$

Uniform electric field

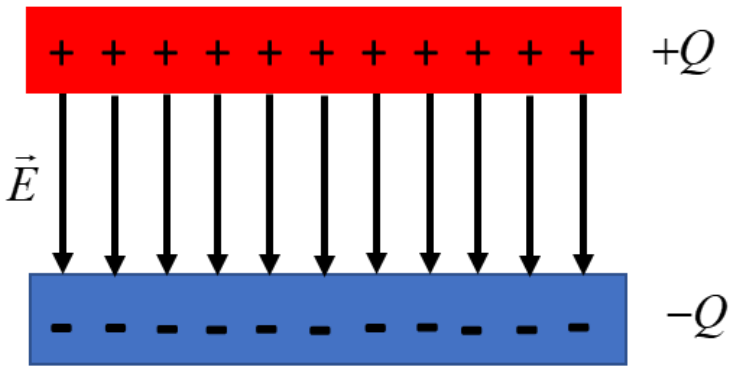

Fig. 10. Uniform electric field: two parallel, uniformly charged plates of opposite sign.

Example 2

A good approximation to a **uniform** (constant) electric field is the electric field between two parallel oppositely charged conducting plates known as a **parallel plate capacitor** (figure 10). A **capacitor** is a passive two-terminal electrical component that stores electrical energy in an electric field. Capacitors are found in most electronic circuits. Your mobile phone only functions because of the capacitors used in the electronic circuits.

A beam of electrons moving in the +X direction with an initial veloicty v_0 enters a region of uniform elctric field $\vec{E}$ directed in the +Y direction generated by a pair of oppositely charged parallel plates (parallel plate capacitor) which has a length x_C in the X direction.

Determine the path of the electron when it is moving through the uniform electric field. What is the vertical distance y_C the electron will be deflected when passing through the uniform electric field.

Descibe the path of the elctron beam after leaving the uniform electric field. The electron beam hits a screen located at a distance x_S from the end of the parallel plate capacitor. What is the vertical deflection y_S of the electron beam from its original trajectory when it strikes the screen?

Solution

Watch Video (concentrate on the motion of charged particles through a uniform electric field).

Review motion with a uniform acceleration

Review [2D] motion in a plane

Think about how to approach the problem by visulaizing the physical situation.

Draw an annoated scientifc diagram.

State the known and unknown physical quantities.

State the equations that you will need.

State the physical principles and concepts needed to solve the problem.

This is a long (difficult ???) problem, but if think about breaking the problem into four smaller problems, then you will find that it is not such a difficult problem.

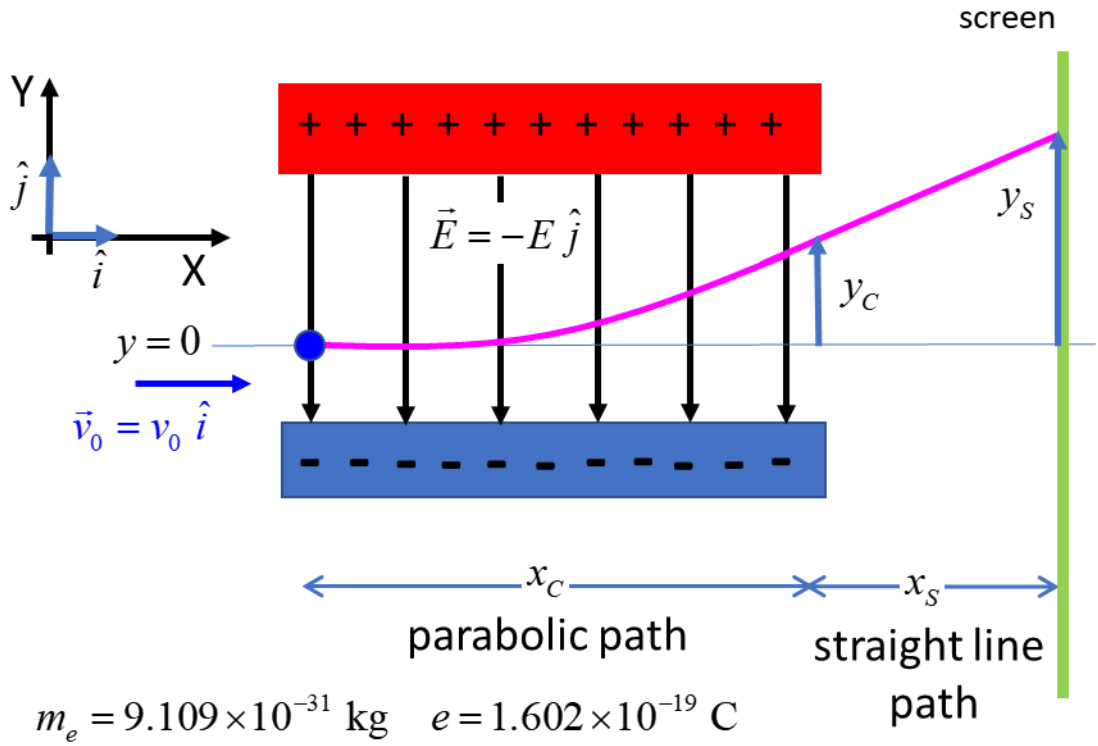

The problem can be solved using the equations for uniform accelerated motion resolved into the X direction and the Y direction.

$$v = v_0 + a\,t$$

$$s = v_0\,t + \tfrac{1}{2}a\,t^2$$

$$v^2 = v_0^{\,2} + 2\,a\,s$$

uniform accelerated motion

$m_e = 9.109 \times 10^{-31}$ kg $\quad e = 1.602 \times 10^{-19}$ C

X motion through capacitor (uniform electric field region)

Initial conditions

$t = 0 \quad v = v_0 \quad a = 0$

Transit time

$s = v_0\,t \quad s = x_C \quad t = ?$

$$t = \frac{x_C}{v_0}$$

Y motion through capacitor (uniform electric field region)

Force acting on electron and its acceleration

$$F_E = eE = m_e a$$

$$a = \frac{eE}{m_e}$$

Initial conditions

$$t = 0 \quad v = 0 \quad a = \frac{eE}{m_e}$$

Time at which electron leaves electric field region

$$t = \frac{x_C}{v_0}$$

Vertical velocity of electron leaving electric field

$$v = v_0 + at \quad v = \left(\frac{eE}{m_e}\right)\left(\frac{x_C}{v_0}\right) = \frac{eEx_C}{m_e v_0}$$

Vertical displacement of electron leaving electric field

$$s = v_0 t + \tfrac{1}{2}at^2 \quad y_C = \left(\tfrac{1}{2}\right)\left(\frac{eE}{m_e}\right)\left(\frac{x_C}{v_0}\right)^2$$

$$y_C = \frac{eEx_C^{\ 2}}{2m_e v_0^{\ 2}}$$

X motion field free region

Initial conditions

$$t = 0 \quad v = v_0 \quad a = 0$$

Time for electron to travel from capacitor to screen

$$s = v_0 t \quad s = x_S \quad t = ?$$

$$t = \frac{x_S}{v_0}$$

Y motion field free region

Initial conditions

$$t = 0 \quad v = v_0 = \frac{e\,E\,x_C}{m\,v_0} \quad a = 0$$

Vertical displacment for position of electron striking screen

$$y_S = y_C + v\,t$$

$$y_C = \frac{e\,E\,x_C^{\;2}}{2\,m_e\,v_0^{\;2}} \quad v = \frac{e\,E\,x_C}{m\,v_0} \quad t = \frac{x_S}{v_0}$$

$$y_S = \frac{e\,E\,x_C^{\;2}}{2\,m_e\,v_0^{\;2}} + \left(\frac{e\,E\,x_C}{m_e\,v_0}\right)\left(\frac{x_S}{v_0}\right)$$

$$y_S = \frac{e\,E\left(x_C^{\;2} + 2\,x_C\,x_S\right)}{2\,m_e\,v_0^{\;2}}$$

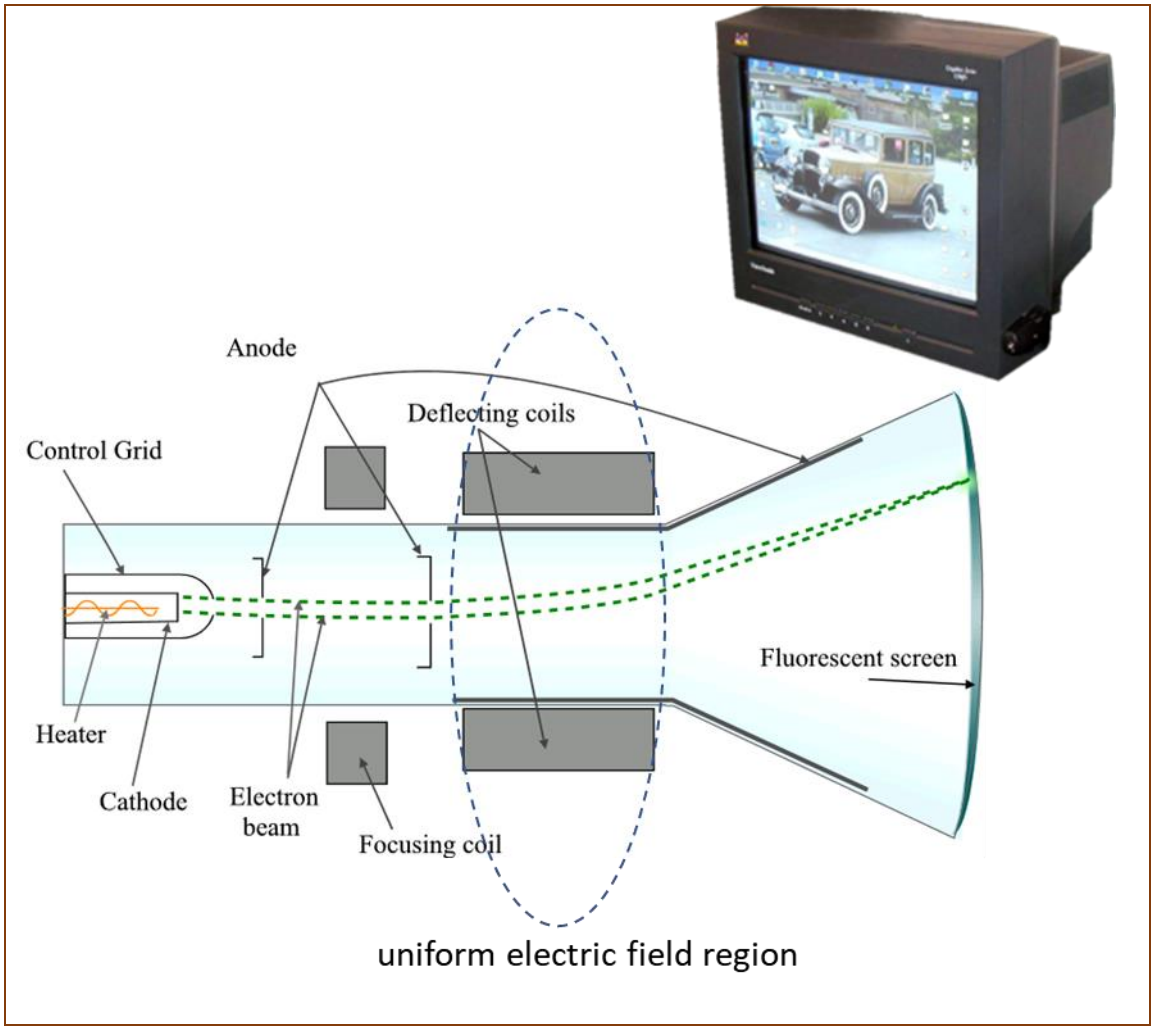

The vertical deflection y_S of the electron on the screen is proportional to the electric field strength between the plates. In cathode ray tubes used in television sets of the past, the path of the electrons through the tube to the screen could be controlled by changing the electric field between the plates of the capacitors.

Anode
Deflecting coils
Control Grid
Fluorescent screen
Heater
Cathode
Electron
beam
Focusing coil
uniform electric field region

Electric fields and conductors

For a conductor in electrostatic equilibrium:

- At every point inside the conductor, the electric field is zero $\vec{E} = 0$. This is because the free electron in the conductor can move and redistribution until the net force acting upon them is zero, so the electric field at every point cancels. There is zero net charge in the interior of the conductor, only the surface of the conductor has a net charge.
- At the conductor's surface, the electric field $\vec{E}$ is always perpendicular to the surface. The charges on the surface distribute themselves so that they will be at rest. So, the force acting on the electrons parallel to the surface must be zero.
- The are no electric field lines within the conductor. The electric field lines either originate or terminate from charges at the surface and the electric field lines are always perpendicular to the surface.
- Charges accumulate on the surface with greater density where the curvature of the surface is greater, at these locations the electric field is stronger.

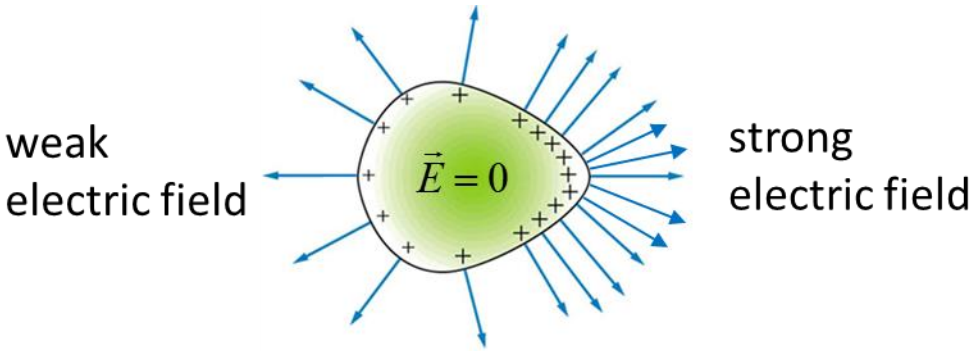

Fig. 11. Positvely charged conductor.

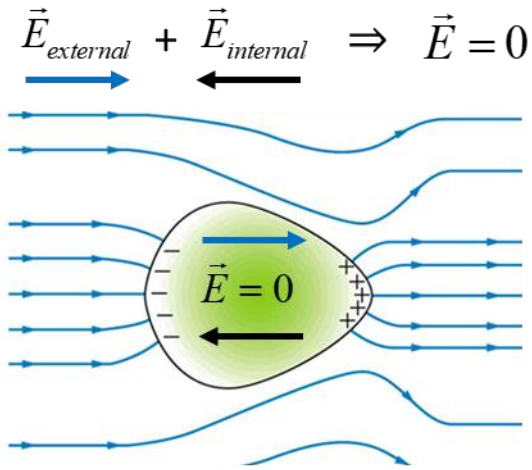

Free electrons move to the left because of the influence of the external electric field. Conductor becomes polarized, creating an internal electric field that opposes the external field.

Fig. 12. A neutal conductor in an external electric field.

Memory Mindmap Summary

On one A4 sheet of paper, make a Mindmap of these notes on electric fields. You can condense these many pages to just one page containing the essential physics that you must commit to memory.

VISUAL PHYSICS ONLINE

If you have any feedback, comments, suggestions or corrections please email Ian Cooper

ian.cooper@sydney.edu.au

Ian Cooper School of Physics University of Sydney

http://www.physics.usyd.edu.au/teach_res/hsp/sp/spHome.htm